COUNT THE ANGLES

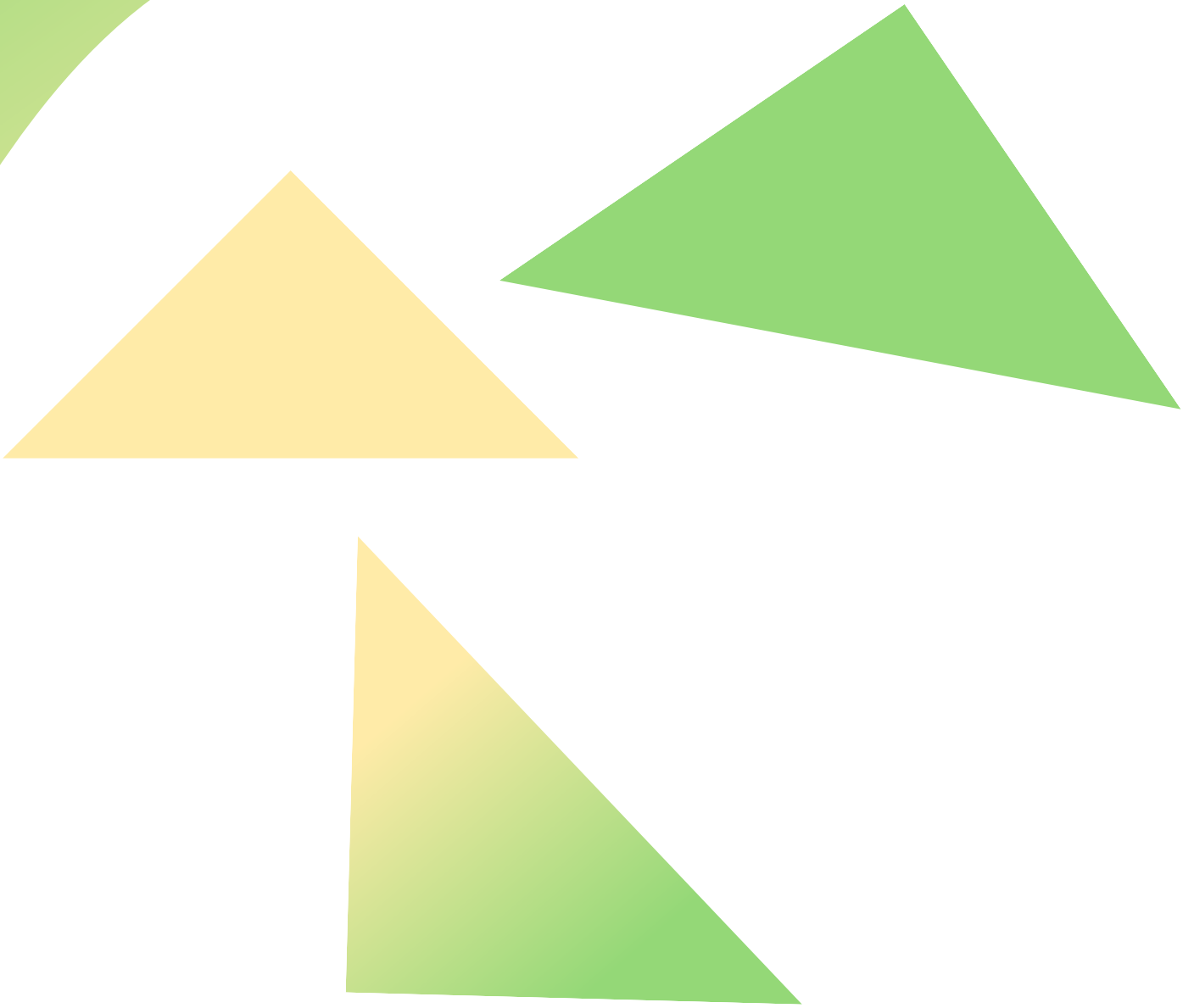

3+3+3=

3x3=

Vedina förlag

COUNT THE ANGLES

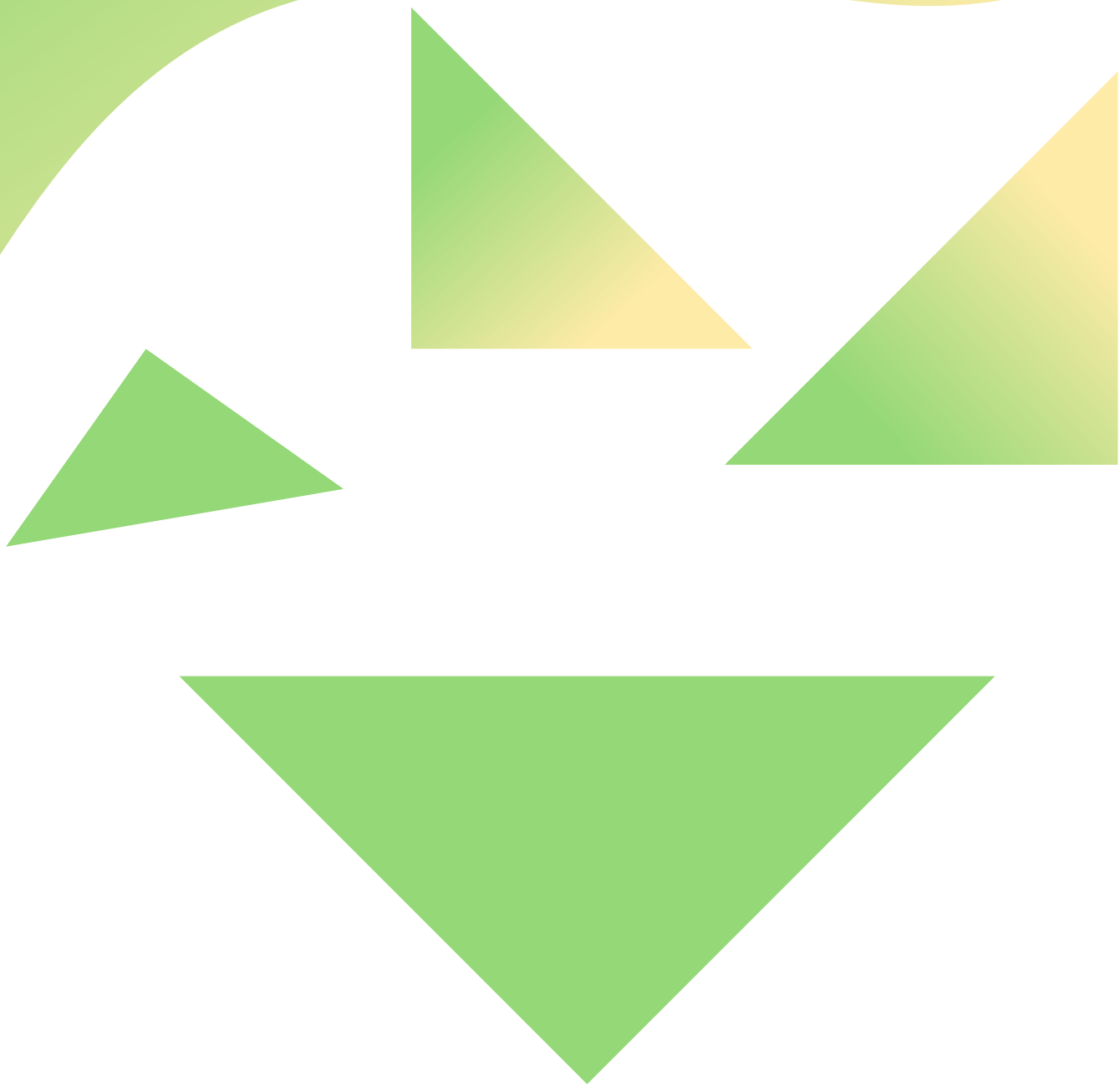

3+3+3+3=

4x3=

Vedina förlag

COUNT THE ANGLES

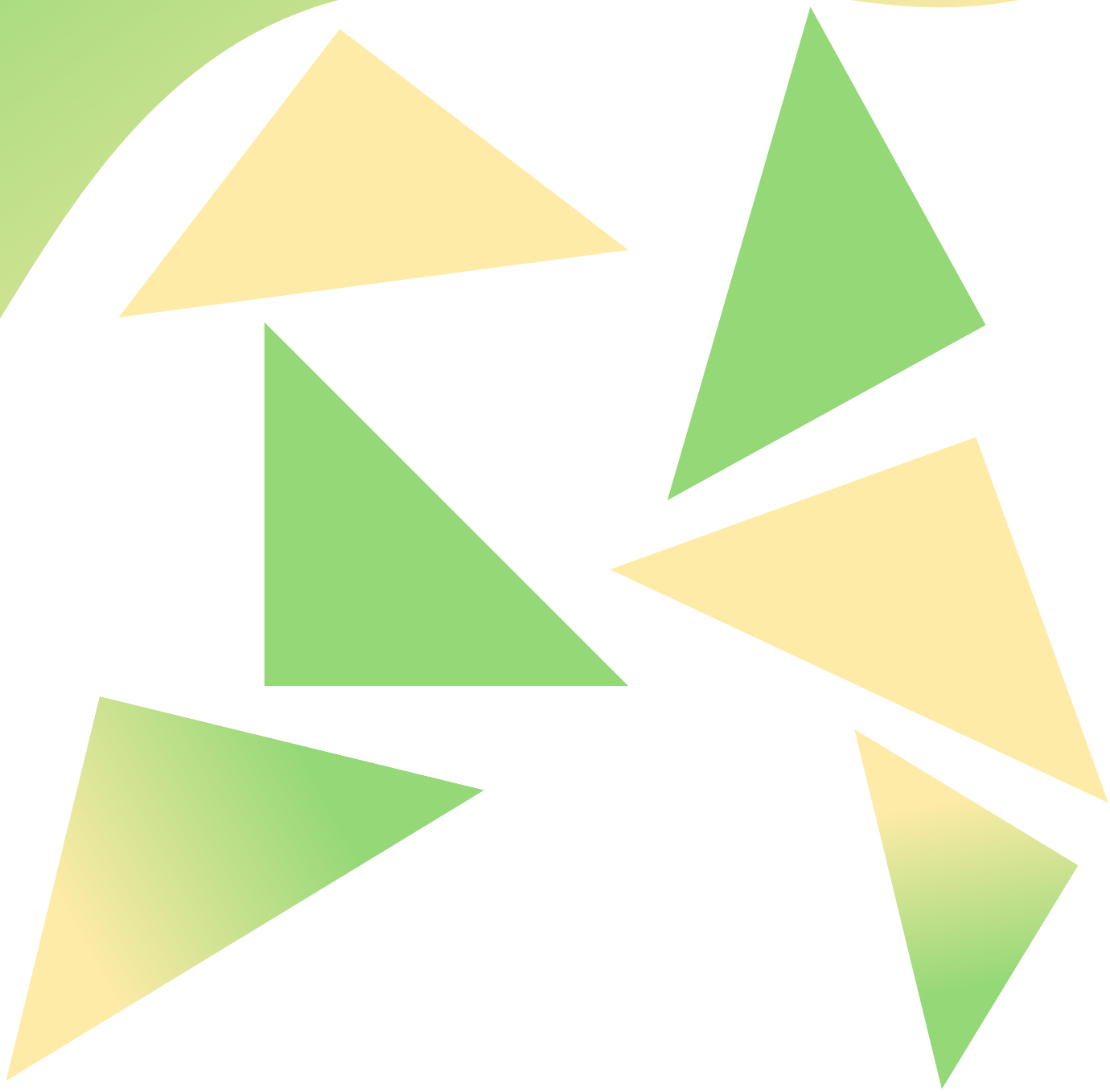

3+3+3+3+3+3=

6x3=

Vedina förlag