COUNT THE LEGS

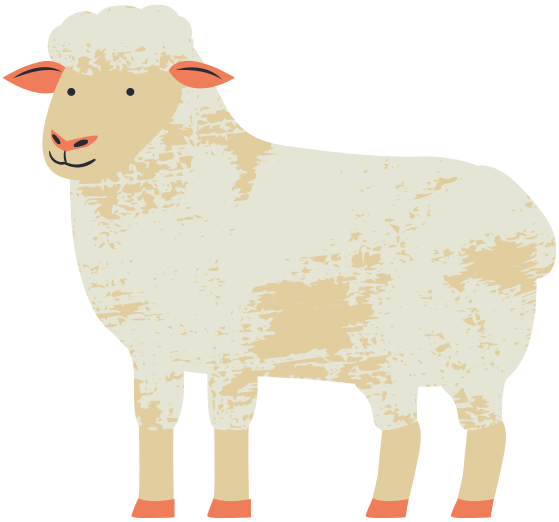

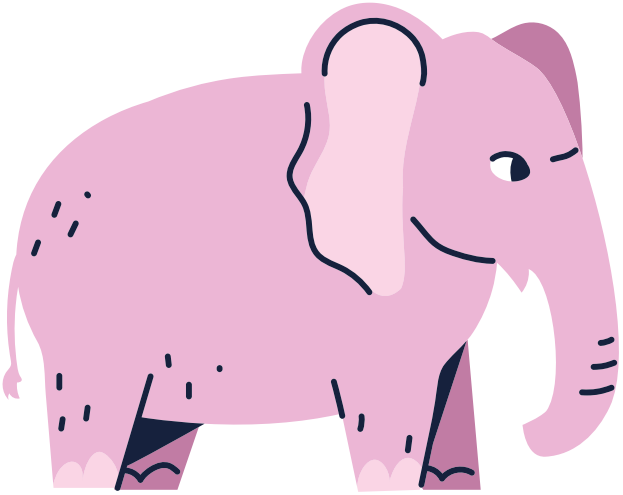

4+4=

2x4=

Vedina förlag

COUNT THE LEGS

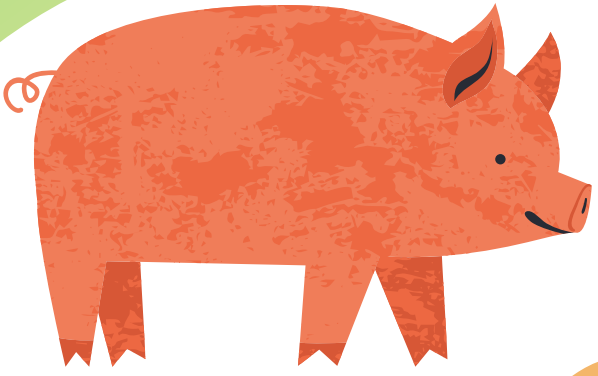

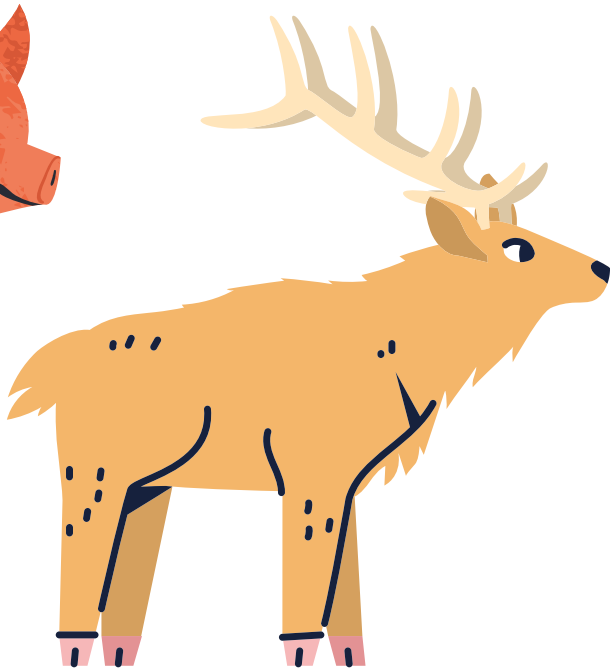

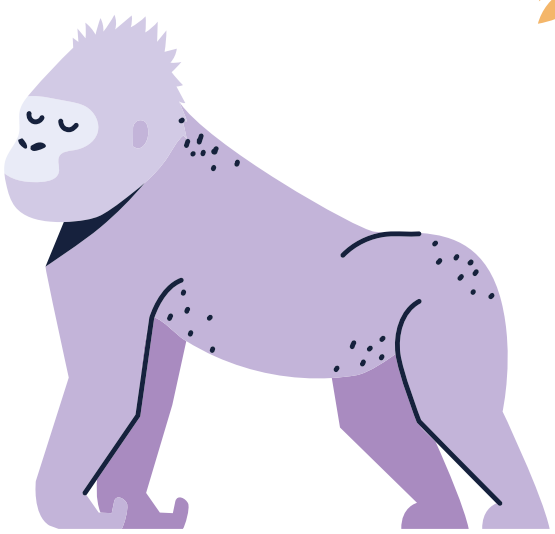

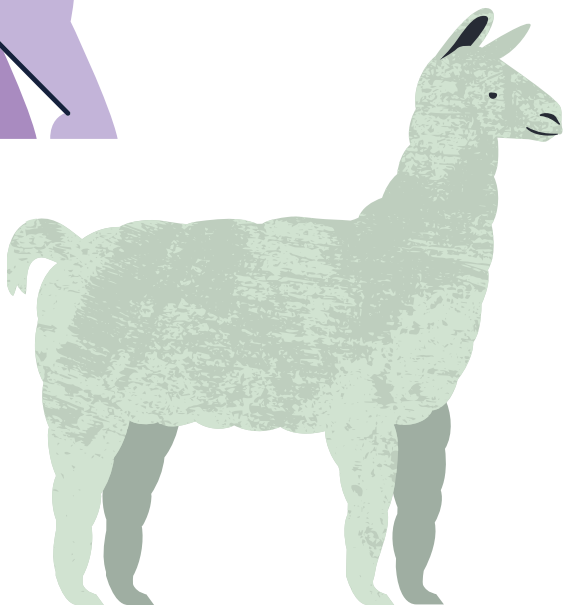

4+4+4+4=

4x4=

Vedina förlag

COUNT THE LEGS

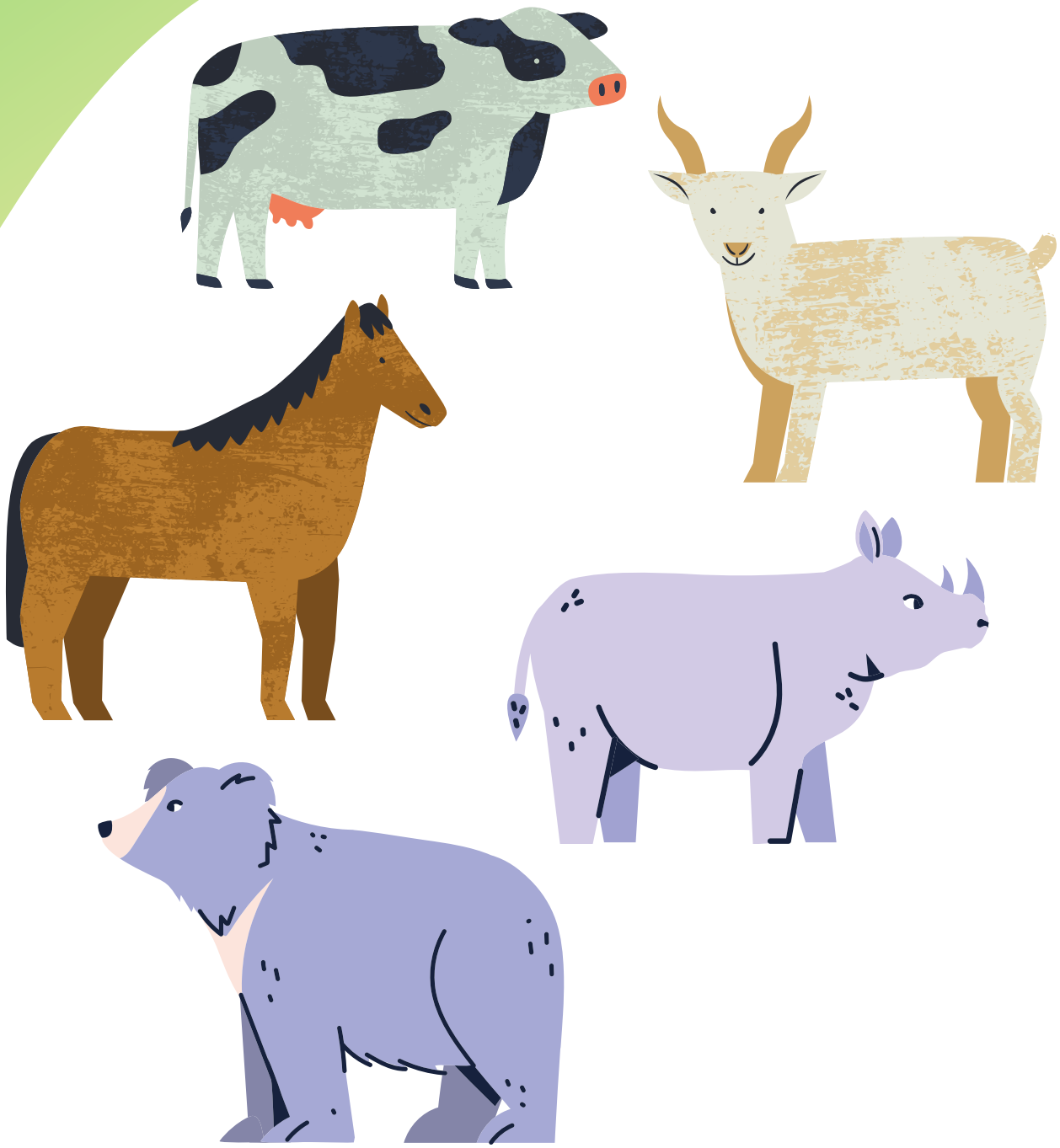

4+4+4+4+4=

5x4=

Vedina förlag